


请你2个、2个地数一数,每种东 西各有几个?并列出乘法算式。







$$1 \times 3 =$$

$$1 \times 5 =$$

$$1 \times 2 =$$

$$1 \times 6 =$$

$$1 \times 7 =$$

$$1 \times 3 =$$

$$1 \times 7 =$$

$$1 \times 4 =$$

$$1 \times 4 =$$

$$1 \times 5 =$$

$$1 \times 6 =$$

$$1 \times 5 =$$

$$1 \times 9 =$$

$$1 \times 4 =$$

$$1 \times 6 =$$

$$1 \times 5 =$$

$$1 \times 8 =$$

$$1 \times 2 =$$

$$1 \times 3 =$$

$$1 \times 9 =$$

$$1 \times 2 =$$

题

$$1 \times 7 =$$

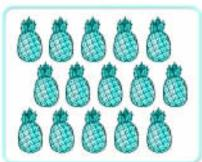
分 秒 对



请你3个、3个地数,每种东西要数几次才能数完?







$$2 \times 2 =$$

$$2 \times 6 =$$

$$2 \times 3 =$$

$$2 \times 5 =$$

$$2 \times 4 =$$

$$2 \times 7 =$$

$$2 \times 9 =$$

$$2 \times 3 =$$

$$2 \times 6 =$$

$$2 \times 7 =$$

$$2 \times 4 =$$

$$2 \times 5 =$$

$$2 \times 7 =$$

$$2 \times 3 =$$

$$2 \times 6 =$$

$$2 \times 4 =$$

$$2 \times 2 =$$

$$2 \times 5 =$$

$$2 \times 7 =$$

$$2 \times 3 =$$

$$2 \times 7 =$$

$$2 \times 4 =$$

$$2 \times 3 =$$

$$2 \times 2 =$$

$$2 \times 1 =$$

$$2 \times 4 =$$

$$2 \times 9 =$$

$$2 \times 8 =$$


$$2 \times 5 =$$

$$2 \times 5 =$$

分 秒 对



数一数 ,图中哪些东西是单数的 ,用 笔圈出来。





3 × 1 =	3 × 2 =	3 × 3 =
3 × 3 =	3 × 4 =	3 × 4 =
3 × 2 =	3 × 6 =	3 × 2 =
3 × 4 =	3 × 5 =	3 × 5 =
3 × 7 =	3 × 3 =	$3 \times 7 =$
3 × 6 =	3 × 7 =	3 × 8 =
3 × 2 =	3 × 8 =	3 × 6 =
3 × 5 =	3 × 1 =	3 × 9 =
3 × 8 =	3 × 9 =	3 × 1 =
3 × 9 =	3 × 4 =	3 × 4 =
3 × 3 =	3 × 8 =	3 × 6 =
3 × 4 =	3 × 7 =	$3 \times 7 =$
3 × 7 =	3 × 3 =	3 × 5 =
3 × 6 =	3 × 6 =	3 × 3 =
3 × 8 =	3 × 2 =	3 × 9 =



下图中,哪种东西最长,用笔圈出来。













$$4 \times 1 =$$
 $4 \times 2 =$ $4 \times 3 =$ $4 \times 2 =$ $4 \times 5 =$ $4 \times 4 =$ $4 \times 6 =$ $4 \times 6 =$ $4 \times 6 =$ $4 \times 6 =$ $4 \times 7 =$ $4 \times 1 =$ $4 \times 6 =$ $4 \times 6 =$

$$4 \times 5 = 4 \times 3 = 4 \times 8 = 4 \times 7 = 4 \times$$

$$4 \times 2 = 4 \times 2 = 4 \times 4 =$$

$$4 \times 4 =$$
 $4 \times 5 =$ $4 \times 6 =$

$$4 \times 8 = 4 \times 8 = 4 \times 8 =$$

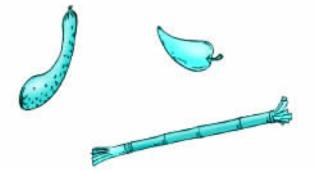
$$4 \times 1 = 4 \times 3 = 4 \times 5 =$$

$$4 \times 5 = 4 \times 7 = 4 \times 3 =$$

$$4 \times 3 = 4 \times 6 = 4 \times 7 =$$




下图中,哪种东西最短,用 笔圈出来。



分

秒

对



5 × 1 =	5 × 2 =	5 × 3 =
5 × 2 =	5 × 4 =	5 × 7 =
5 × 3 =	5 × 6 =	5 × 6 =
5 × 4 =	5 × 8 =	5 × 5 =
5 × 5 =	5 × 3 =	5 × 2 =
5 × 6 =	5 × 1 =	5 × 8 =
5 × 7 =	5 × 5 =	5 × 9 =
5 × 8 =	5 × 7 =	5 × 4 =
5 × 9 =	5 × 9 =	5 × 1 =
5 × 3 =	5 × 2 =	5 × 7 =
5 × 4 =	5 × 5 =	5 × 5 =
5 × 6 =	5 × 7 =	5 × 3 =
5 × 8 =	5 × 3 =	5 × 2 =
5 × 7 =	5 × 6 =	5 × 9 =
5 × 2 =	5 × 4 =	5 × 8 =

题



6

发力。数一数,下面的东西哪种最多?在最多的后面打。





6 × 1 =	6 × 2 =	6 × 3 =
6 × 2 =	6 × 5 =	6 × 5 =
6 × 3 =	6 × 3 =	6 × 7 =
6 × 4 =	6 × 4 =	6 × 6 =
6 × 5 =	6 × 7 =	6 × 1 =
6 × 6 =	6 × 9 =	6 × 2 =
6 × 7 =	6 × 8 =	6 × 4 =
6 × 8 =	6 × 1 =	6 × 6 =
6 × 9 =	6 × 3 =	6 × 9 =
6 × 2 =	6 × 2 =	6 × 8 =
6 × 4 =	6 × 5 =	6 × 1 =
6 × 7 =	6 × 6 =	6 × 4 =
6 × 8 =	6 × 8 =	6 × 5 =
6 × 3 =	6 × 3 =	6 × 7 =
6 × 6 =	6 × 7 =	$6 \times 6 =$

分

秒 对



请看图列出乘法算式。

















$$7 \times 1 =$$

$$7 \times 2 =$$

$$7 \times 5 =$$

$$7 \times 2 =$$

$$7 \times 4 =$$

$$7 \times 7 =$$

$$7 \times 3 =$$

$$7 \times 6 =$$

$$7 \times 2 =$$

$$7 \times 4 =$$

$$7 \times 7 =$$

$$7 \times 1 =$$

$$7 \times 3 =$$

$$7 \times 8 =$$

$$7 \times 3 =$$

$$7 \times 8 =$$

$$7 \times 9 =$$

$$7 \times 5 =$$

$$7 \times 9 =$$

$$7 \times 2 =$$

$$7 \times 7 =$$

$$7 \times 7 =$$

$$7 \times 4 =$$

$$7 \times 2 =$$

$$7 \times 7 =$$

$$7 \times 6 =$$

$$7 \times 4 =$$

$$7 \times 3 =$$

$$7 \times 5 =$$

$$7 \times 4 =$$

$$7 \times 3 =$$

$$7 \times 6 =$$



下图中,哪种动物和其他的不同类,用笔圈出来。













8	×	1	=
---	---	---	---

$$8 \times 2 =$$

$$8 \times 3 =$$

$$8 \times 4 =$$

$$8 \times 5 =$$

$$8 \times 3 =$$

$$8 \times 6 =$$

$$8 \times 7 =$$

$$8 \times 4 =$$

$$8 \times 7 =$$

$$8 \times 5 =$$

$$8 \times 5 =$$

$$8 \times 6 =$$

$$8 \times 3 =$$

$$8 \times 3 =$$

$$8 \times 4 =$$

$$8 \times 7 =$$

$$8 \times 5 =$$

$$8 \times 7 =$$

$$8 \times 5 =$$

$$8 \times 6 =$$

$$8 \times 7 =$$

$$8 \times 2 =$$

8

分

秒 对



下图中,哪种东西和其他的不同类,用笔圈出来。














- $9 \times 1 =$
- $9 \times 2 =$
- $9 \times 3 =$
- $9 \times 4 =$
- $9 \times 5 =$
- $9 \times 6 =$
- $9 \times 7 =$
- 9 × 8 =
- 9 **x** 9 =
- 9 **x** 2 =
- 9 × 4 =
- $9 \times 5 =$
- $9 \times 6 =$
- $9 \times 7 =$
- 9 × 8 =

- $9 \times 2 =$
- 9 × 4 =
- $9 \times 5 =$
- $9 \times 6 =$
- $9 \times 7 =$
- 9 × 8 =
 - $9 \times 3 =$
 - 9 × 1 =
- 9 **x** 9 =
 - 9 × 2 =
 - $9 \times 5 =$
- $9 \times 6 =$
- 9 × 8 =
- $9 \times 4 =$
 - 9 × 7 =

- $9 \times 3 =$
- $9 \times 7 =$
- 9 × 5 =
- 9 × 4 =
- 9 × 6 =
- 9 × 8 =
- $9 \times 2 =$
- 9 × 1 =
- 9 × 3 =
- 9 × 9 =
- 9 × 2 =
- 9 × 4 =
- $9 \times 5 =$
- $9 \times 7 =$
- 9 × 6 =



找一找,哪些东西的数量相同, 用线连起来。



2 × 5 =	4 × 5 =	3 × 8 =
7 × 6 =	3 × 2 =	4 × 7 =
5 × 4 =	1 × 4 =	5 × 5 =
4 × 6 =	7 × 4 =	6 × 4 =
1 × 6 =	6 × 7 =	7 × 3 =
3 × 3 =	5 × 3 =	2 x 4 =
5 × 5 =	1 × 7 =	3 × 9 =
4 × 7 =	3 × 6 =	4 × 4 =
3 × 6 =	2 × 3 =	6 × 7 =
4 × 2 =	6 × 5 =	5 × 6 =
5 × 6 =	4 × 7 =	2 × 7 =
2 × 7 =	7 × 7 =	1 × 8 =

2 × 8 =

 $3 \times 5 =$

 $4 \times 6 =$

2 × 2 =

 $4 \times 3 =$

 $7 \times 5 =$

秒 对

题

分

 $1 \times 1 =$

6 × 1 =

 $7 \times 3 =$



想一想,下图中的两艘轮船,哪 艘在航行,用笔圈出来。





1 × 2 =	4 × 4 =	9 × 6 =
2 × 3 =	6 × 6 =	5 × 1 =
$3 \times 4 =$	8 × 8 =	6 × 2 =
4 × 5 =	9 × 9 =	7 × 3 =
5 × 6 =	2 × 4 =	8 × 4 =
6 × 7 =	3 × 5 =	9 x 5 =
7 × 8 =	4 × 6 =	6 × 1 =
8 x 9 =	5 × 7 =	7 × 2 =
3 × 1 =	6 × 8 =	8 × 3 =
4 × 2 =	7 × 9 =	9 × 4 =
5 × 3 =	4 × 1 =	7 × 1 =
6 × 4 =	5 × 2 =	8 × 2 =
7 × 5 =	6 × 3 =	9 × 3 =
8 × 6 =	7 × 4 =	8 × 1 =
9 × 7 =	8 × 5 =	9 × 2 =



想一想,哪两种物品有关联,请 你用线连起来。





















5 ×	3 =
-----	-----

$$6 \times 4 =$$

$$4 \times 8 =$$

$$3 \times 6 =$$

$$6 \times 7 =$$

$$2 \times 8 =$$

$$5 \times 1 =$$

$$3 \times 5 =$$

$$2 \times 7 =$$

$$4 \times 3 =$$

$$7 \times 6 =$$

$$5 \times 7 =$$

$$3 \times 3 =$$

$$9 \times 3 =$$

$$6 \times 4 =$$

$$5 \times 5 =$$

$$7 \times 3 =$$

$$9 \times 2 =$$

$$4 \times 7 =$$

$$1 \times 6 =$$

$$9 \times 1 =$$

$$6 \times 6 =$$

$$4 \times 2 =$$

$$5 \times 3 =$$

$$6 \times 5 =$$

$$9 \times 3 =$$

$$1 \times 9 =$$

$$7 \times 7 =$$

$$3 \times 7 =$$

$$4 \times 5 =$$

对

分 秒




发表体 数一数,下面分别有多少元钱? 将金额写在右边的 中。



3 × 4 =	2 × 7 =	4 × 5 =
8 × 7 =	8 × 4 =	2 × 6 =
7 × 2 =	6 × 6 =	5 × 6 =
4 × 6 =	9 × 3 =	6 × 2 =
9 x 8 =	2 × 4 =	1 × 4 =
5 × 3 =	8 × 2 =	5 × 3 =
6 × 8 =	3 × 4 =	2 × 4 =
4 × 5 =	6 × 3 =	4 × 2 =
7 × 4 =	5 × 6 =	9 × 5 =
3 × 5 =	3 × 3 =	3 × 5 =
7 × 7 =	2 × 5 =	8 × 4 =
5 × 2 =	6 × 4 =	3 × 9 =
6 × 3 =	5 × 5 =	4 × 7 =
4 × 5 =	6 × 2 =	7 × 9 =
9 × 7 =	5 × 7 =	9 × 7 =



数一数,下面的图形分别是由多少块积木组成的?将正确的数字填在 中。



$$3 \times 7 =$$

$$8 \times 6 =$$

$$7 \times 4 =$$

$$6 \times 7 =$$

$$5 \times 3 =$$

$$9 \times 4 =$$

$$7 \times 7 =$$

$$3 \times 9 =$$

$$3 \times 6 =$$
 $4 \times 4 =$

$$3 \times 6 =$$

$$4 \times 9 =$$

$$7 \times 5 =$$

$$6 \times 6 =$$

$$5 \times 7 =$$

$$4 \times 3 =$$

$$3 \times 5 =$$



先仔细看看左边的图,然后在右 边找出相同的图形,把它圈出来。











$$2 \times 6 =$$

$$3 \times 5 =$$

$$3 \times 4 =$$

$$3 \times 2 =$$

$$5 \times 8 =$$

$$2 \times 5 =$$

$$5 \times 7 =$$

$$7 \times 6 =$$

$$3 \times 7 =$$

$$8 \times 3 =$$

$$4 \times 3 =$$

$$6 \times 3 =$$

$$6 \times 5 =$$

$$4 \times 7 =$$

$$4 \times 7 =$$

$$6 \times 5 =$$

$$5 \times 6 =$$

$$7 \times 2 =$$

$$9 \times 3 =$$

$$7 \times 9 =$$

$$2 \times 7 =$$

$$9 \times 5 =$$

$$5 \times 9 =$$

$$2 \times 9 =$$

$$7 \times 7 =$$

$$9 \times 9 =$$

$$6 \times 7 =$$

$$4 \times 8 =$$

$$3 \times 8 =$$

$$2 \times 2 =$$

分

秒 对

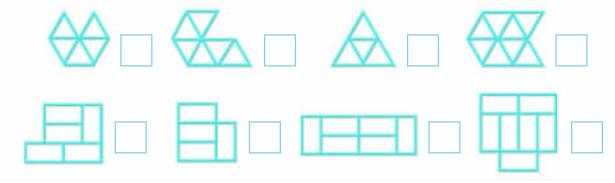
题

 $2 \times 2 =$

15



比一比,下面的图形哪个大,哪个小?请你按大小在 中分别写上1、2、3、4。



$$5 \times 8 =$$

$$4 \times 6 =$$

$$5 \times 2 =$$

$$4 \times 1 =$$

$$3 \times 7 =$$

$$7 \times 6 =$$

$$7 \times 5 =$$

$$5 \times 9 =$$

$$4 \times 5 =$$

$$3 \times 4 =$$

$$8 \times 4 =$$

$$7 \times 8 =$$

$$6 \times 6 =$$

$$6 \times 6 =$$

$$3 \times 9 =$$

$$3 \times 3 =$$

$$6 \times 5 =$$

$$1 \times 2 =$$

$$7 \times 7 =$$

$$4 \times 7 =$$

$$5 \times 2 =$$

$$8 \times 7 =$$

$$2 \times 6 =$$

$$3 \times 6 =$$

$$3 \times 5 =$$

$$4 \times 7 =$$

$$6 \times 4 =$$

$$7 \times 9 =$$

$$9 \times 6 =$$

$$7 \times 3 =$$

$$6 \times 8 =$$

$$2 \times 3 =$$

$$2 \times 4 =$$

$$2 \times 7 =$$



小动物们在进行跳绳比赛,谁的 绳最粗?用笔圈出来。











1	×	3	=
- 1	\sim	J.	

$$9 \times 4 =$$

$$3 \times 3 =$$

$$4 \times 8 =$$

$$7 \times 5 =$$

$$6 \times 5 =$$

$$6 \times 4 =$$

$$3 \times 6 =$$

$$7 \times 2 =$$

$$3 \times 2 =$$

$$4 \times 4 =$$

$$5 \times 7 =$$

$$3 \times 7 =$$

$$9 \times 3 =$$

$$2 \times 1 =$$

$$9 \times 7 =$$

$$4 \times 4 =$$

$$9 \times 5 =$$

$$4 \times 3 =$$

$$6 \times 1 =$$

$$8 \times 6 =$$

$$6 \times 1 =$$

$$7 \times 7 =$$

$$5 \times 4 =$$

$$5 \times 8 =$$

分

秒 对

题

6 =

17



比一比,哪只杯子里的水最多, 用笔圈出来。











6	×	6	=
---	---	---	---

$$4 \times 3 =$$

$$3 \times 5 =$$

$$7 \times 2 =$$

$$8 \times 6 =$$

$$5 \times 7 =$$

$$2 \times 4 =$$

$$7 \times 3 =$$

$$5 \times 4 =$$

$$3 \times 8 =$$

$$8 \times 1 =$$

$$3 \times 9 =$$

$$5 \times 6 =$$

$$4 \times 2 =$$

$$6 \times 7 =$$

$$4 \times 6 =$$

$$6 \times 2 =$$

$$3 \times 7 =$$

$$5 \times 4 =$$

$$9 \times 6 =$$

$$7 \times 7 =$$

$$2 \times 1 =$$

$$7 \times 5 =$$

$$5 \times 4 =$$

$$3 \times 2 =$$

$$3 \times 6 =$$

分 秒 对



下图中,哪种车跑得最快? 用笔圈出来。



分

秒 对_

题







19

2 × 🔲 = 12	2 × 🔲 = 16	2 × = 6
2 × = 14	2 × 🔲 = 2	2 × 🔲 = 10
2 × 🔲 = 4	2 × 🗌 = 14	2 × 🔲 = 8
2 × = 8	2 × 🔲 = 6	2 × 🗌 = 12
2 × = 10	2 × 🔲 = 8	2 × 🔲 = 4
2 × = 6	2 × 🔲 = 10	2 × = 2
2 × = 18	2 × 🗌 = 18	2 × 🔲 = 18
2 × 🔲 = 16	2 × 🔲 = 4	2 × 🔲 = 16
2 × = 2	2 × 🗌 = 12	2 × 🔲 = 6
2 × 🔲 = 6	2 × 🔲 = 10	2 × 🔲 = 4
2 × 🔲 = 14	2 x = 8	2 × 🔲 = 8
2 × 🔲 = 8	2 × 🔲 = 4	2 × 🗌 = 12
2 × 🔲 = 4	2 × 🔲 = 6	2 × 🔲 = 10
2 × 🔲 = 12	2 × _ = 2	2 × 🔲 = 2
2 × - 10	2 × - 10	2 × - 10



下图中,哪种动物跑得最快? 用笔圈出来。











3	×		=	3
---	---	--	---	---



下面有內地 少元?请你在 下面有两组钱币,每组分别是多 中填上正确的金额。



4 × = 4	4 × = 12
4 × = 24	4 × = 8
4 × = 12	4 × = 20
4 × = 20	4 × = 32
4 × = 28	4 × = 36
4 × = 16	4 × = 16
4 × = 32	4 × = 4
4 × = 36	4 × = 24
4 × = 8	4 × = 28
4 × = 4	4 × = 12
4 × = 20	4 × = 4
4 × = 12	4 × = 8
4 × = 24	4 × = 20
4 × = 36	4 × = 24
4 × = 32	4 × = 36
题	21
	4 × = 24 4 × = 12 4 × = 20 4 × = 28 4 × = 16 4 × = 32 4 × = 36 4 × = 4 4 × = 20 4 × = 12 4 × = 36 4 × = 36 4 × = 32



下图中,哪种食品的形状和其他的不同?用笔圈出来。













	5 × = 5	5 × = 10	5 × = 35
	5 × = 15	5 × = 35	5 × = 20
	5 × = 25	5 × = 40	5 × = 10
	5 × = 10	5 × = 30	5 × = 5
	5 × = 20	5 × = 45	5 × = 15
	5 × = 30	5 × = 15	5 × = 30
	5 × = 35	5 × = 20	5 × = 45
	5 × = 45	5 × = 25	5 × = 40
	5 × = 40	5 × = 5	5 × = 25
	5 × = 25	5 × = 10	5 × = 10
	5 × = 15	5 × = 20	5 × = 5
	5 × = 10	5 × = 35	5 × = 20
	5 × = 35	5 × = 30	5 × = 35
	5 × = 40	5 × = 40	5 × = 40
	5 × = 45	5 × = 45	5 × = 15
22/		分	秒 对 题

23



下图中,哪些东西放在外面?请 你把它们圈出来。



分

秒

对





6 × 🗌 = 12	6 × = 6	6 × = 18
6 × = 18	6 × = 36	6 × = 30
6 × = 6	6 × = 18	6 × 🗌 = 24
6 × = 30	6 × = 24	6 × = 6
6 × = 24	6 × = 30	6 × = 12
6 × = 42	6 × = 42	6 × = 36
6 × = 54	6 × = 54	6 × = 42
6 × = 48	6 × = 12	6 × = 54
6 × = 36	6 × = 48	6 × = 48
6 × = 12	6 × = 18	6 × = 12
6 × = 18	6 × = 36	6 × = 18
6 × = 30	6 × = 30	6 × = 6
6 × = 24	6 × = 24	6 × = 30
6 × = 36	6 × 🗌 = 12	6 × = 24
6 × = 48	6 × = 54	6 × = 48



下图中,哪种东西的形状和其他 的不同?请你圈出来。











7 × = 14	7 × = 21	7 × = 7
7 × = 21	7 × = 63	7 × 🗌 = 21
7 × = 49	7 × = 56	7 × = 35
7 × = 35	7 × = 7	7 × = 49
7 × = 42	7 × = 49	7 × 🔲 = 14
7 × = 7	7 × = 28	7 × = 7
7 × = 56	7 × = 42	7 × = 28
7 × = 63	7 × = 35	7 × = 42
7 × = 28	7 × = 14	7 × = 63
7 × = 21	7 × = 21	7 × = 21
7 × = 14	7 × = 49	7 × = 56
7 × = 35	7 × = 28	7 × 🔲 = 14
7 × = 42	7 × = 42	7 × = 28
7 × = 63	7 × = 7	7 × = 49
7 × = 7	7 × 🗌 = 35	7 × 🔲 = 42
2 4	分	秒 对 题



请将下图中的小狗按从矮到高的 顺序排队,将序号填在 中。



















г		╗
		- 1
		- 1
		- 1
		- 1
_		_

秒



下图中,哪种东西比较细?请你用笔圈出来。





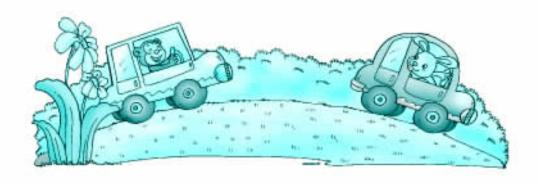


9	×	=	1	8

27



想一想,哪辆车在上坡?用 笔圈出来。




× 4 = 8	\sim 5 = 20	× 3 = 15
× 8 = 24	×3 = 21	× 4 = 16
× 2 = 18	× 9 = 27	\sim 6 = 24
× 6 = 12	× 6 = 36	\times 5 = 35
× 4 = 36	\times 5 = 30	×7 = 28
× 7 = 63	\times 5 = 45	×2 = 14
× 8 = 72	\times 4 = 32	× 8 = 40
× 5 = 45	\times 7 = 14	× 9 = 54
× 8 = 48	×8 = 24	×2 = 12
× 9 = 63	× 2 = 16	\sim 5 = 30
× 8 = 32	\times 5 = 35	× 6 = 36
\sim 6 = 54	× 6 = 18	× 3 = 27
\sim 5 = 30	× 3 = 12	× 4 = 16
× 9 = 27	\times 7 = 28	× 9 = 81
= 3 = 9	× 9 = 36	\times 7 = 21
分秒	对题	



28/

想一想,哪些动物会生蛋?用 笔圈出来。



× 5 = 10	× 5 = 20	× 2 = 6
×8 = 24	× 9 = 36	× 4 = 16
× 6 = 36	\times 7 = 14	×7 = 35
×7 = 56	× 6 = 12	× 6 = 24
× 9 = 18	× 3 = 15	× 3 = 27
\times 5 = 35	× 3 = 18	×8 = 64
× 4 = 16	× 4 = 28	× 5 = 20
× 2 = 12	× 6 = 48	× 2 = 10
× 8 = 40	× 9 = 36	\times 5 = 45
× 6 = 30	\times 5 = 45	×7 = 63
\times 5 = 35	× 2 = 8	× 9 = 36
\times 3 = 9	\times 7 = 35	\times 5 = 40
× 2 = 4	× 6 = 54	× 8 = 32
× 3 = 15	× 8 = 72	×7 = 28
× 8 = 48	× 6 = 30	× 3 = 15
	分分	



先仔细看看左边的图,然后将右 图中相同的图形用笔圈出来。











×9 = 72

29

× 4 = 8	× 3 = 18	\times 5 = 10
\times 7 = 14	× 6 = 12	× 9 = 36
× 6 = 30	× 3 = 21	× 6 = 24
× 3 = 15	× 4 = 16	×7 = 7
\times 5 = 10	× 8 = 40	× 4 = 32
× 9 = 36	× 9 = 27	x 3 = 12
× 6 = 24	× 8 = 8	x 3 = 9
× 5 = 20	× 5 = 25	×8 = 56
× 2 = 4	× 6 = 36	\sim 5 = 45
× 9 = 9	$ = \times 3 = 24 $	× 4 = 20
× 2 = 12	\sim 7 = 49	× 4 = 8
× 4 = 16	× 9 = 18	\sim 7 = 21
× 5 = 35	× 8 = 48	× 5 = 30
\times 9 = 54	\times 4 = 20	\times 6 = 36


 \times 8 = 48 \times 6 = 42

题

分 秒 对




这些图形是由哪几种几何图形组 成的?想一想,说一说。



2	×	=	12	



想一想,空格中应摆什么图形? 请画上。

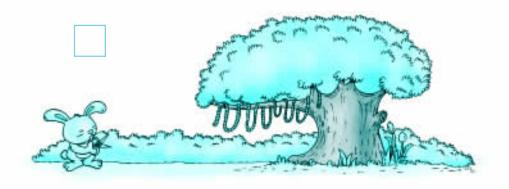


4	×	=	1	2
_			- 1	_



32/

想一想,绳子可以剪成几段?把 答案填在 中。



5 × = 25	3 × 🗌 = 27	7 × _ = 7
3 × 🗌 = 15	4 × = 20	2 × = 14
4 × = 32	5 × = 25	5 × = 30
4 × 🔲 = 16	7 × = 49	3 × = 9
2 × 🗌 = 18	9 × = 45	8 × 🗌 = 24
3 × 🗌 = 12	6 × = 42	5 × = 10
5 × = 30	8 × = 64	4 × 🔲 = 8
6 × 🗌 = 42	3 × = 24	9 × 🔲 = 27
7 × = 28	7 × 🔲 = 35	6 × 🗌 = 36
8 × 🗌 = 24	5 × = 40	2 × 🔲 = 16
3 × 🗌 = 21	2 × = 14	7 × 🔲 = 42
9 × = 54	6 × = 12	5 × = 35
5 × = 10	4 × = 32	8 × 🗌 = 32
4 × = 8	8 × = 56	9 × = 45
6 × 🗌 = 48	7 × 🗌 = 28	4 × = 16

分

秒

对____



想一想,哪艘船装的东西多?用 笔圈出来。





$$2 \times 1 =$$

$$3 \times 3 =$$

$$4 \times 6 =$$

$$5 \times 9 =$$

$$5 \times 5 =$$

$$5 \times 2 =$$

$$4 \times 9 =$$

$$4 \times 2 =$$

$$8 \times 3 =$$

$$3 \times 7 =$$

$$3 \times 9 =$$

$$7 \times 1 =$$

$$6 \times 6 =$$

$$2 \times 7 =$$

$$9 \times 2 =$$

$$7 \times 2 =$$

$$3 \times 4 =$$

$$5 \times 6 =$$

$$2 \times 6 =$$

$$2 \times 9 =$$

$$6 \times 2 =$$

$$6 \times 3 =$$

$$8 \times 5 =$$

$$9 \times 4 =$$

$$9 \times 1 =$$

$$4 \times 6 =$$

$$7 \times 6 =$$

$$4 \times 4 =$$

$$2 \times 5 =$$

$$5 \times 2 =$$

$$3 \times 5 =$$

$$9 \times 3 =$$

$$4 \times 4 =$$

$$7 \times 6 =$$

$$6 \times 8 =$$

$$9 \times 3 =$$

$$4 \times 3 =$$

$$3 \times 5 =$$

$$7 \times 7 =$$

分

秒 对

题

33

趣味乘法



想一想,图中的水果哪个是横切的,哪个是纵切的,将横切的水果用笔圈出来。











$$2 \times 2 =$$

$$4 \times 2 =$$

$$3 \times 2 =$$

$$5 \times 2 =$$

$$3 \times 5 =$$

$$4 \times 5 =$$

$$6 \times 3 =$$

$$2 \times 6 =$$

$$2 \times 8 =$$

$$9 \times 2 =$$

$$3 \times 3 =$$

$$4 \times 6 =$$

$$5 \times 5 =$$

$$3 \times 7 =$$

$$4 \times 7 =$$

$$7 \times 1 =$$

$$4 \times 9 =$$

$$7 \times 5 =$$

$$9 \times 4 =$$

$$3 \times 4 =$$

$$2 \times 3 =$$

$$8 \times 6 =$$

$$4 \times 4 =$$

$$9 \times 7 =$$

$$9 \times 2 =$$

$$7 \times 4 =$$

$$2 \times 7 =$$

$$3 \times 9 =$$

$$3 \times 5 =$$

$$6 \times 6 =$$



请将下面的图案二等分。











$$5 \times 2 =$$

$$3 \times 2 =$$

$$4 \times 5 =$$

$$8 \times 7 =$$

$$7 \times 9 =$$

$$3 \times 4 =$$

$$2 \times 4 =$$

$$3 \times 9 =$$

$$8 \times 8 =$$

$$6 \times 2 =$$

$$7 \times 5 =$$

$$9 \times 3 =$$

$$6 \times 4 =$$

$$4 \times 8 =$$

$$7 \times 7 =$$

$$3 \times 5 =$$

$$6 \times 3 =$$

$$8 \times 7 =$$

$$7 \times 4 =$$

$$5 \times 4 =$$

$$7 \times 6 =$$

$$7 \times 3 =$$

$$2 \times 7 =$$

$$5 \times 6 =$$

$$3 \times 3 =$$

$$7 \times 5 =$$

$$3 \times 7 =$$

$$5 \times 9 =$$

$$6 \times 2 =$$

趙昧乘法



找一找,图中哪一个是不同性质 的东西,用笔圈出来。















$$6 \times 5 =$$

$$4 \times 9 =$$

$$9 \times 8 =$$

$$6 \times 3 =$$

$$2 \times 4 =$$

$$4 \times 5 =$$

$$4 \times 4 =$$

$$9 \times 3 =$$

$$3 \times 2 =$$

$$5 \times 6 =$$

$$7 \times 3 =$$

$$9 \times 1 =$$

$$4 \times 7 =$$

$$5 \times 3 =$$

$$5 \times 2 =$$

$$2 \times 6 =$$

$$7 \times 7 =$$

$$9 \times 3 =$$

$$8 \times 4 =$$

$$2 \times 2 =$$

$$3 \times 6 =$$

$$6 \times 5 =$$

$$7 \times 6 =$$

$$9 \times 2 =$$

$$4 \times 1 =$$

$$8 \times 6 =$$

$$2 \times 5 =$$

$$4 \times 7 =$$

$$3 \times 4 =$$

分 秒 对



找一找,图中哪一个是不同性质的物品,用笔圈出来。









$3 \times 7 =$	5 × 2 =	5 × 1 =
5 × 4 =	7 × 9 =	9 x 2 =
4 × 6 =	2 × 8 =	7 × 3 =

$$5 \times 7 = 3 \times 6 = 4 \times 4 = 2 \times 6 = 2 \times 7 = 2 \times 8 = 2 \times$$

$$3 \times 9 = 5 \times 3 = 3 \times 6 =$$

$$7 \times 4 = 3 \times 3 = 4 \times 2 =$$

$$8 \times 8 = 7 \times 7 = 7 \times 2 =$$

$$5 \times 3 = 3 \times 4 = 9 \times 1 =$$

$$7 \times 2 = 6 \times 5 = 5 \times 2 =$$

$$8 \times 5 = 8 \times 3 = 6 \times 4 =$$

$$2 \times 5 =$$
 $5 \times 5 =$ $3 \times 2 =$

$$5 \times 5 = 4 \times 6 = 2 \times 2 =$$

$$9 \times 7 = 7 \times 5 = 4 \times 8 =$$

$$8 \times 4 = \qquad \qquad 8 \times 9 = \qquad \qquad 5 \times 7 =$$



考考你 找一找,把属于同类性质的物品 用线连起来。













7 × = 35

38/





2 × = 16	\times 3 = 9	5 × = 10
\times 3 = 9	7 × = 28	x 3 = 18
4 × = 20	\times 9 = 45	4 × = 28
\times 5 = 10	6 × = 48	\times 6 = 54
6 × = 30	\times 5 = 15	9 × = 27
\times 7 = 21	7 × = 42	\times 4 = 20
5 × = 25	× 9 = 81	7 × = 42
× 8 = 32	4 × = 20	$\times 2 = 14$
7 × = 49	× 6 = 36	8 × = 24
× 7 = 35	5 × = 10	\times 5 = 35
3 × 🔲 = 24	\times 5 = 25	9 × 🔲 = 72
× 6 = 12	7 × = 21	\times 6 = 42
4 × = 16	× 4 = 36	8 × = 40
\times 5 = 45	8 × = 56	×8 = 16

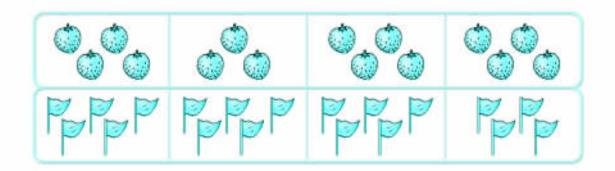
 \times 6 = 30 7 × \square = 49

分 秒 对

3 9



请在每组图中找出不同数量的 东西,用笔圈出来。



4 × = 12	× 8 = 40	4 × 🔲 = 20
\times 4 = 32	7 × = 35	\times 3 = 6
7 × = 21	\times 5 = 15	5 × = 25
\times 9 = 36	4 × = 28	\times 5 = 30
5 × = 20	× 6 = 18	4 × 🔲 = 16
\times 3 = 24	8 × = 56	\times 7 = 35
9 × = 45	\times 3 = 27	6 × 🔲 = 18
\times 4 = 28	9 × = 36	$\times 4 = 28$
8 × = 40	\times 7 = 14	7 × = 49
\sim 6 = 30	8 × = 24	×8 = 16
5 × = 15	\sim 6 = 42	9 × 🔲 = 45
\times 7 = 35	9 × = 54	\times 7 = 42
6 × = 36	× 8 = 64	6 × 🔲 = 24
×8 = 48	2 × 🔲 = 14	× 6 = 6
5 × = 25	×7 = 49	9 × 🔲 = 18

分

对

秒



下图中的汽车 ,有的开得动 ,有的开不动 , 请将开得动的汽车用笔圈出来。







题





3 × = 18	\times 5 = 25	3 × 🔲 = 15
×2 = 14	4 × = 24	\times 5 = 10
4 × = 12	\times 7 = 35	4 × = 20
\times 7 = 21	6 × = 30	×7 = 28
5 × = 10	$\times 4 = 8$	5 × = 25
\times 9 = 36	2 × 🔲 = 18	\times 4 = 32
6 × = 36	\times 6 = 18	9 × = 81
×8 = 16	7 × 🔲 = 56	× 9 = 18
5 × = 20	\times 5 = 40	8 × 🔲 = 24
\times 7 = 7	9 × = 72	$\times 4 = 36$
3 × = 27	\sim 6 = 42	2 × 🗌 = 12
× 8 = 32	7 × 🔲 = 14	× 5 = 35
4 × = 28	× 4 = 16	4 × 🔲 = 24
× 6 = 12	8 × 🔲 = 64	×7 = 21
5 × = 40	\times 3 = 27	9 × = 9

分

秒

对



每只小动物的果盘里原来都有8个水果,它们吃掉了几个?把答案写在 中。

























$$1 \times 20 =$$

$$3 \times 11 =$$

$$4 \times 13 =$$

$$5 \times 14 =$$

$$9 \times 13 =$$

$$3 \times 17 =$$

$$7 \times 10 =$$

$$2 \times 16 =$$

$$2 \times 16 =$$

$$9 \times 11 =$$

$$7 \times 15 =$$

$$3 \times 16 =$$



下图中,哪一种东西的数量是 20 , 把它圈出来。

0000000000







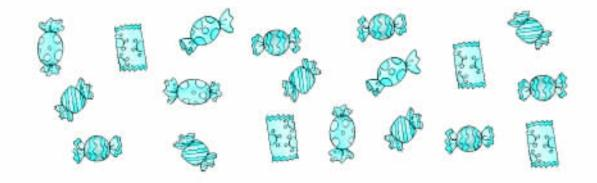
7 × 14 =	6 × 13 =	4 × 13 =
3 × 13 =	2 × 16 =	6 × 12 =
9 × 12 =	6 × 17 =	5 × 10 =
8 × 11 =	4 × 14 =	7 × 16 =
6 × 16 =	5 × 13 =	3 × 17 =
2 × 14 =	2 × 16 =	5 × 15 =
1 × 15 =	6 × 11 =	2 × 14 =
7 × 13 =	4 × 12 =	6 × 13 =
5 × 12 =	7 × 13 =	4 × 12 =
6 × 15 =	6 × 14 =	3 × 15 =
2 × 16 =	2 × 15 =	7 × 12 =
6 × 13 =	9 × 16 =	8 × 10 =
5 × 11 =	3 × 15 =	5 × 18 =
8 × 15 =	4 × 15 =	6 × 15 =
4 × 18 =	7 × 17 =	2 × 19 =

分

秒 对



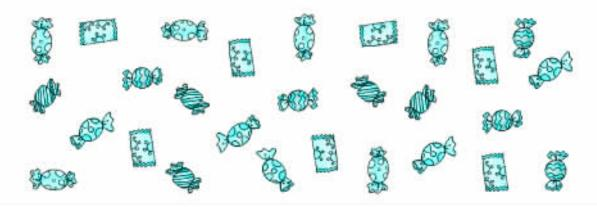
想一想,5颗糖果分一组,可以分几组,还剩几颗?



3 × 12 =	8 × 11 =	5 × 15 =
4 × 13 =	2 × 15 =	3 × 18 =
6 × 10 =	5 × 16 =	4 × 16 =
8 × 11 =	4 × 17 =	5 × 12 =
4 × 15 =	3 × 13 =	6 × 11 =
5 × 12 =	4 × 14 =	2 × 16 =
5 × 17 =	8 × 12 =	4 × 14 =
7 × 16 =	2 × 15 =	3 × 11 =
6 × 14 =	3 × 11 =	7 × 13 =
9 × 11 =	2 × 17 =	4 × 12 =
3 × 16 =	4 × 15 =	8 × 10 =
7 × 11 =	3 × 16 =	2 × 18 =
6 × 13 =	5 × 14 =	3 × 13 =
3 × 15 =	7 × 12 =	8 × 15 =
4 × 16 =	6 × 15 =	5 × 13 =



想一想,10 颗糖果分一组,可以分 几组,还剩几颗?



4 × 🔲 = 60	5 × = 95	2 × = 30
5 × = 75	9 × = 99	8 × 🔲 = 88
3 × = 42	1 × = 19	2 x = 34
1 × = 30	7 × = 77	4 × = 64
9 × = 99	5 × = 75	5 × = 70
7 × = 91	4 × = 48	2 x = 32
8 × = 40	6 × = 66	3 × = 45
6 × = 84	3 × = 57	4 × = 48
3 × = 54	7 × = 77	6 × = 84
6 × = 72	9 × = 81	5 × = 95
7 × = 84	2 × 🔲 = 36	4 × = 56
8 × = 88	4 × = 68	7 × = 70
4 × = 72	3 × = 51	9 x = 90
3 × = 60	5 × = 80	3 x = 39
8 × = 96	6 × = 78	5 × = 60

分

秒

对



3个小朋友各有5块巧克力,合起 来共有几块?请列一道乘法算式。



6 × = 96	3 × = 54	5 × = 55
5 × = 90	8 × = 88	4 × = 48
7 × = 84	5 × = 50	3 × = 39
3 × = 45	7 × = 91	6 × = 72
4 × = 56	3 × = 57	2 × 🔲 = 26
7 × = 98	6 × = 66	7 × = 84
3 × = 54	2 × = 40	8 × = 96
6 × = 60	7 × = 98	6 × = 78
9 × = 90	4 × = 52	2 × = 28
2 × = 32	2 × = 22	5 × = 60
4 × = 68	3 × = 51	3 × = 45
1 × = 14	8 × = 96	4 × = 68
5 × = 60	7 × = 77	7 × = 70
8 × = 96	5 × = 85	8 × = 88
6 × = 66	4 × = 76	7 × = 84
分 秒 对	题	4 5

分

秒

对



46

下图中,哪一个数字最大?把它圈出来。

$$\frac{2}{65}$$
 $\frac{36}{79}$ $\frac{36}{88}$ $\frac{74}{55}$ $\frac{22}{55}$

$$12 \times 2 =$$
 $10 \times 2 =$ $15 \times 2 =$ $14 \times 2 =$ $13 \times 2 =$ $19 \times 2 =$ $11 \times 2 =$ $16 \times 2 =$ $15 \times 2 =$ $17 \times 2 =$ $18 \times 2 =$ $18 \times 2 =$ $17 \times 2 =$ $18 \times 2 =$ $17 \times 2 =$ $11 \times 2 =$ $11 \times 2 =$ $17 \times 2 =$ $11 \times 2 =$

分

秒

对



数一数 , 下面的钱币合起来 是几元 ?













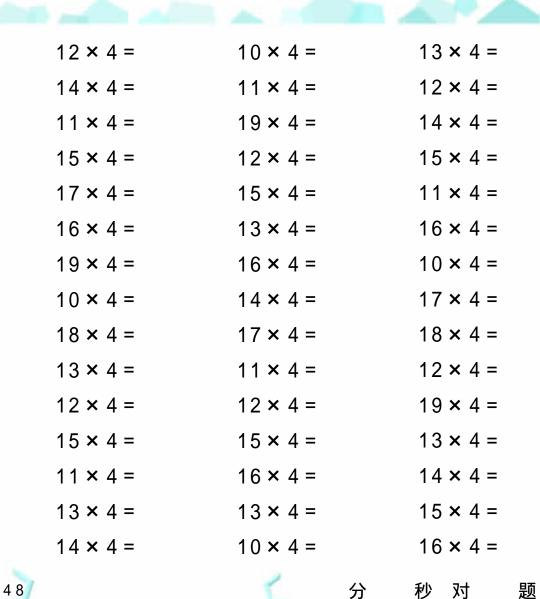


12 × 3 =	14 × 3 =	11 × 3 =
14 × 3 =	13 × 3 =	15 × 3 =
11 × 3 =	10 × 3 =	16 × 3 =
15 × 3 =	11 × 3 =	19 × 3 =
13 × 3 =	17 × 3 =	12 × 3 =
16 × 3 =	16 × 3 =	10 × 3 =
17 × 3 =	18 × 3 =	17 × 3 =
19 × 3 =	15 × 3 =	13 × 3 =
18 × 3 =	19 × 3 =	11 × 3 =
10 × 3 =	14 × 3 =	19 × 3 =
14 × 3 =	12 × 3 =	14 × 3 =
16 × 3 =	11 × 3 =	15 × 3 =
17 × 3 =	16 × 3 =	12 × 3 =
19 × 3 =	15 × 3 =	18 × 3 =
12 × 3 =	17 × 3 =	17 × 3 =



下图中,哪几种东西的数量是双数的?用笔圈出来。







下图中,哪几种东西的数量是单数的?用笔圈出来。

وي معموم الزارازار







12 × 5	; =	13 ×	5 =	11 × 5 =
14 × 5	; =	12 ×	5 =	13 × 5 =
10 × 5	; =	14 ×	5 =	10 × 5 =
11 × 5	; =	15 ×	5 =	17 × 5 =
13 × 5	; =	10 ×	5 =	12 × 5 =
15 × 5	; =	11 ×	5 =	14 × 5 =
17 × 5	; =	17 ×	5 =	16 × 5 =
18 × 5	; =	18 ×	5 =	18 × 5 =
16 × 5	; =	19 ×	5 =	19 × 5 =
19 × 5	; =	16 ×	5 =	15 × 5 =
10 × 5	; =	11 ×	5 =	11 × 5 =
12 × 5	; =	13 ×	5 =	10 × 5 =
14 × 5	; =	14 ×	5 =	17 × 5 =
13 × 5	; =	10 ×	5 =	14 × 5 =
11 × 5	; =	12 ×	5 =	12 × 5 =



请按61-80的顺序填写数字。

61	6566	
73	77	80

11 × 6 =	12 × 6 =	13 × 6 =
13 × 6 =	10 × 6 =	15 × 6 =
14 × 6 =	11 × 6 =	12 × 6 =
10 × 6 =	13 × 6 =	14 × 6 =
12 × 6 =	15 × 6 =	10 × 6 =
15 × 6 =	17 × 6 =	11 × 6 =
17 × 6 =	19 × 6 =	17 × 6 =
19 × 6 =	16 × 6 =	16 × 6 =
16 × 6 =	18 × 6 =	19 × 6 =
18 × 6 =	14 × 6 =	12 × 6 =
11 × 6 =	10 × 6 =	18 × 6 =
10 × 6 =	12 × 6 =	14 × 6 =
12 × 6 =	13 × 6 =	11 × 6 =
13 × 6 =	16 × 6 =	13 × 6 =
15 × 6 =	11 × 6 =	10 × 6 =

分_

对

秒




请按81-100的顺序填写数字。

82	85	87	
	94	98	100

$$12 \times 7 =$$
 $15 \times 7 =$
 $11 \times 7 =$
 $13 \times 7 =$
 $15 \times 7 =$
 $15 \times 7 =$
 $15 \times 7 =$
 $16 \times 7 =$
 $16 \times 7 =$
 $16 \times 7 =$
 $10 \times 7 =$
 $18 \times 7 =$
 $10 \times 7 =$
 $14 \times 7 =$
 $19 \times 7 =$
 $10 \times 7 =$
 $14 \times 7 =$
 $14 \times 7 =$
 $10 \times 7 =$
 $10 \times 7 =$
 $10 \times 7 =$
 $11 \times 7 =$



沙海 池塘中有两条样子相同的鱼,找 一找,用笔圈出来。



10 × 8 =	12 × 8 =	13 × 8 =
12 × 8 =	14 × 8 =	15 × 8 =
11 × 8 =	15 × 8 =	10 × 8 =
13 × 8 =	16 × 8 =	12 × 8 =
15 × 8 =	17 × 8 =	14 × 8 =
17 × 8 =	13 × 8 =	16 × 8 =
14 × 8 =	10 × 8 =	11 × 8 =
19 × 8 =	11 × 8 =	19 × 8 =
18 × 8 =	19 × 8 =	17 × 8 =
16 × 8 =	18 × 8 =	18 × 8 =
10 × 8 =	10 × 8 =	10 × 8 =
13 × 8 =	12 × 8 =	12 × 8 =
11 × 8 =	13 × 8 =	11 × 8 =
12 × 8 =	11 × 8 =	13 × 8 =
14 × 8 =	15 × 8 =	14 × 8 =
	100	

分

秒

对____



多考你 下图中,哪些动物属于同一类? 请你圈出来。

















12 × 9 =	13 × 9 =	15 × 9 =
11 × 9 =	12 × 9 =	10 × 9 =
13 × 9 =	11 × 9 =	18 × 9 =
10 × 9 =	15 × 9 =	12 × 9 =
18 × 9 =	14 × 9 =	11 × 9 =
17 × 9 =	10 × 9 =	13 × 9 =
19 × 9 =	18 × 9 =	19 × 9 =
14 × 9 =	16 × 9 =	16 × 9 =
16 × 9 =	17 × 9 =	15 × 9 =
15 × 9 =	19 × 9 =	18 × 9 =
11 × 9 =	12 × 9 =	17 × 9 =
10 × 9 =	11 × 9 =	12 × 9 =
12 × 9 =	10 × 9 =	10 × 9 =
13 × 9 =	13 × 9 =	13 × 9 =
14 × 9 =	16 × 9 =	11 × 9 =
	11 × 9 = 13 × 9 = 10 × 9 = 18 × 9 = 17 × 9 = 19 × 9 = 14 × 9 = 16 × 9 = 15 × 9 = 11 × 9 = 10 × 9 = 12 × 9 = 13 × 9 =	$11 \times 9 =$ $12 \times 9 =$ $13 \times 9 =$ $11 \times 9 =$ $10 \times 9 =$ $15 \times 9 =$ $18 \times 9 =$ $14 \times 9 =$ $17 \times 9 =$ $10 \times 9 =$ $18 \times 9 =$ $18 \times 9 =$ $16 \times 9 =$ $16 \times 9 =$ $17 \times 9 =$



请在钟面上画指针,标出时间。



4:00



3:30



6:00

分

秒

对

5 5




分

秒

对

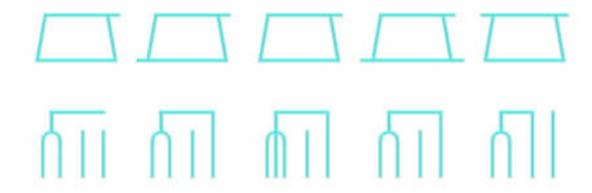
数一数 , 下图中的几种动物各有 多少只 ? 把数字写在相应的 中。



13× = 52	11× = 66	12× = 24
14× = 28	10× = 70	15 × 🗌 = 15
17× = 51	16× = 80	13× = 91
15× = 15	13× = 52	14× = 56
12× = 60	15× = 60	11× = 11
11× = 88	17× = 17	16× = 32
12× = 36	18× = 90	19× = 38
13× = 39	19× = 57	10× = 60
14× = 56	12× = 84	18× = 72
13× = 78	13× = 65	15× = 75
10× = 80	11× = 44	17× = 68
15× = 45	16× = 48	13× = 26
12× = 72	12× = 96	14× = 70
18× = 54	15× = 30	12× = 48
19× = 38	14× = 84	15× = 45



请将相同的图形用笔圈出来。



12×		= 36
-----	--	------

$$11 \times \Box = 55$$

$$14 \times \Box = 42$$

$$10 \times \square = 50$$

$$17 \times \square = 34$$



请将相同的图形用笔圈出来。





















- \times 6 = 72
- \times 5 = 60
- x4 = 48

- \times 9 = 90
- \times 7 = 14
- × 1 = 15

- $\times 1 = 14$
- $\times 3 = 36$
- $\times 4 = 64$

- ×8 = 80
- \times 4 = 76
- \times 7 = 84

- \times 2 = 32
- $\times 2 = 34$
- \times 5 = 90

- \times 5 = 55
- $\times 2 = 38$
- \times 3 = 51

- \times 7 = 84
- \times 5 = 75
- \times 7 = 70

- \times 3 = 30
- \times 3 = 42
- $\times 2 = 34$

- \times 4 = 64
- \times 5 = 80
- $\times 2 = 38$

- \times 5 = 90
- \times 2 = 28
- \times 3 = 30

- ×8 = 88
- \times 4 = 40
- ×8 = 96

- ×1 = 12
- × 3 = 51
- ×7 = 91

- × 3 = 51
- \times 4 = 60
- \times 2 = 32

- \times 7 = 70
- \times 3 = 54
- $\times 8 = 80$


- $\times 2 = 38$
- \times 4 = 52
- \times 5 = 70

分

秒 对



小动物们在玩捉迷藏,请你用方 位词说说,它们藏在什么地方。



x 1 = 12	×2 = 22	× 3 = 51
\times 9 = 90	\times 4 = 52	\times 5 = 60
× 4 = 76	× 5 = 60	\times 3 = 33
×2 = 36	× 6 = 78	\times 4 = 48
x 1 = 10	= 30	× 6 = 84
× 6 = 90	\times 7 = 77	× 3 = 36
\times 4 = 68	= 3 = 48	\times 7 = 70
\times 5 = 70	$\times 4 = 40$	$\times 4 = 44$
×2 = 22	$\times 2 = 32$	\times 5 = 65
\times 4 = 56	\times 5 = 60	\times 9 = 90
\sim 7 = 91	$\times 4 = 72$	× 6 = 66
× 6 = 78	$\times 4 = 56$	\sim 3 = 39
\times 5 = 60	\times 3 = 57	\times 4 = 56
×7 = 84	\times 7 = 77	× 7 = 35
× 8 = 80	$\times 4 = 68$	× 8 = 96

分

秒

对



下图中,哪些物品是椭圆形的?用笔圈出来。









59



分

秒

对





x 1 = 10	×2 = 32	× 4 = 48
× 6 = 72	\times 5 = 55	\times 3 = 51
× 5 = 65	\times 7 = 84	\times 5 = 65
×2 = 20	× 2 = 38	\times 7 = 35
× 3 = 54	\times 4 = 72	\sim 6 = 84
×4 = 68	\times 6 = 66	\times 4 = 52
x 1 = 18	\times 7 = 70	× 8 = 80
×7 = 91	\times 4 = 48	\times 5 = 70
× 6 = 84	\times 3 = 39	× 2 = 22
× 5 = 70	$\times 4 = 40$	× 3 = 36
×4 = 56	\times 6 = 78	\times 4 = 56
× 9 = 90	× 6 = 84	×8 = 96
× 1 = 14	\times 3 = 36	×7 = 77
× 4 = 80	× 6 = 72	× 2 = 32
$\times 3 = 51$	\times 7 = 35	\times 5 = 60

趣味乘法



哪个娃娃最大,哪个娃娃最小? 说说娃娃是按什么顺序排队的。





















10 × 9 =	11 × 6 =	12 × 1 =
12 × 7 =	13 × 7 =	11 × 6 =
11 × 4 =	12 × 4 =	13 × 5 =
13 × 5 =	12 × 7 =	15 × 7 =
19 × 6 =	10 × 7 =	14 × 3 =
14 × 2 =	16 × 3 =	18 × 2 =
16 × 3 =	17 × 4 =	12 × 2 =
15 × 5 =	13 × 6 =	16 × 4 =
12 × 1 =	15 × 1 =	15 × 4 =
18 × 4 =	11 × 5 =	13 × 2 =
14 × 7 =	12 × 6 =	12 × 8 =
19 × 2 =	16 × 1 =	10 × 5 =
11 × 6 =	17 × 2 =	17 × 3 =
12 × 8 =	18 × 3 =	11 × 4 =
19 × 5 =	10 × 9 =	15 × 3 =

分

秒

对



雪地里停着两辆车,其中一辆没下雪时就停在那儿了。找一找,用笔圈出来。



13 × 6 =	12 × 5 =	$14 \times 5 =$
15 × 4 =	11 × 3 =	12 × 6 =
16 × 2 =	10 × 5 =	18 × 1 =
11 × 3 =	13 × 6 =	10 × 7 =
10 × 5 =	14 × 2 =	19 × 3 =
14 × 3 =	13 × 5 =	15 × 6 =
17 × 5 =	14 × 3 =	17 × 4 =
19 × 4 =	17 × 2 =	16 × 2 =
11 × 6 =	13 × 6 =	13 × 5 =
10 × 4 =	17 × 3 =	11 × 3 =
14 × 8 =	19 × 2 =	16 × 4 =
12 × 5 =	12 × 8 =	11 × 9 =
13 × 6 =	11 × 6 =	12 × 6 =
11 × 8 =	14 × 4 =	16 × 5 =
16 × 4 =	17 × 1 =	15 × 5 =



下图中,哪艘船跑得比较快?用 笔圈出来。





13 × 2 =	12 × 4 =	13 × 5 =
14 × 4 =	11 × 5 =	17 × 1 =
15 × 3 =	13 × 8 =	10 × 4 =
14 × 8 =	15 × 6 =	13 × 7 =
18 × 9 =	18 × 2 =	17 × 8 =
17 × 2 =	10 × 6 =	12 × 5 =
13 × 5 =	17 × 7 =	13 × 2 =
12 × 8 =	15 × 7 =	15 × 3 =
10 × 6 =	16 × 6 =	11 × 6 =
12 × 2 =	14 × 4 =	12 × 7 =
11 × 2 =	13 × 6 =	18 × 2 =
15 × 4 =	17 × 3 =	14 × 7 =
14 × 7 =	12 × 4 =	12 × 8 =
11 × 8 =	13 × 3 =	13 × 3 =
13 × 9 =	15 × 5 =	15 × 7 =

分____

秒

对




想一想,左边的图可以分割成右 边哪几个小图?用笔圈出来。



15 × 5 =	14 × 3 =	12 × 4 =
13 × 4 =	11 × 5 =	16 × 4 =
17 × 3 =	15 × 7 =	18 × 2 =
12 × 8 =	12 × 8 =	19 × 5 =
10 × 4 =	20 × 3 =	10 × 8 =
15 × 9 =	11 × 8 =	11 × 2 =
19 × 2 =	10 × 5 =	13 × 6 =
14 × 4 =	18 × 3 =	15 × 6 =
11 × 5 =	14 × 9 =	14 × 7 =
16 × 7 =	12 × 5 =	17 × 3 =
13 × 8 =	15 × 6 =	12 × 8 =
10 × 4 =	15 × 7 =	18 × 2 =
17 × 4 =	14 × 3 =	16 × 5 =
16 × 5 =	17 × 8 =	15 × 3 =
14 × 2 =	16 × 4 =	$13 \times 3 =$



找一找,把下面的单数用笔圈出来。



13 × 7 =	12 × 9 =	14 × 4 =
15 × 9 =	17 × 3 =	11 × 5 =
12 × 6 =	15 × 8 =	16 × 7 =
11 × 4 =	13 × 4 =	13 × 8 =
14 × 5 =	16 × 3 =	20 × 3 =
16 × 3 =	18 × 4 =	15 × 9 =
13 × 3 =	15 × 3 =	10 × 4 =
15 × 5 =	14 × 2 =	12 × 8 =
14 × 6 =	12 × 1 =	17 × 3 =
16 × 7 =	19 × 2 =	13 × 4 =
19 × 1 =	10 × 6 =	16 × 5 =
10 × 3 =	11 × 5 =	15 × 5 =
17 × 2 =	13 × 3 =	14 × 2 =
15 × 4 =	16 × 7 =	17 × 8 =
12 × 7 =	14 × 3 =	12 × 2 =

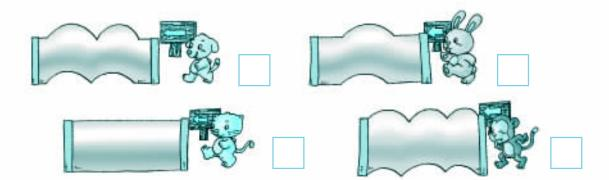
分

秒

对

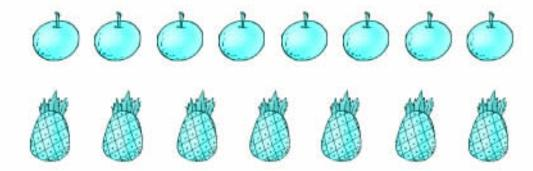


想一想,哪只小动物钻得比较快? 由快到慢按1、2、3、4的顺序写出来。





数一数,苹果和菠萝一样多吗? 有几种方法使两排水果变成一样多?





比一比,哪个数字大,哪个数字 小?请在 中填写上>或<号。

10	11	6	5	20	24	15	17
IU		U		4 0 L			



考考 请你在右边的框中找出与左边相 反的图形,用笔圈出来。

